MathFLIX CHALLENGE

How many lines of Symmetry?

Draw the indicated number of lines to show symmetry.

Lines of Symmetry	Polygon
1	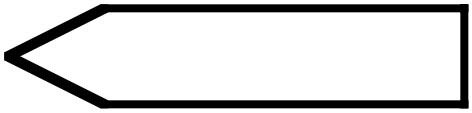
2	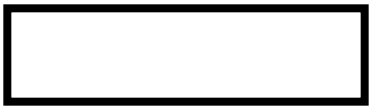
3	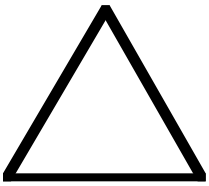
4	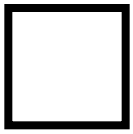
5	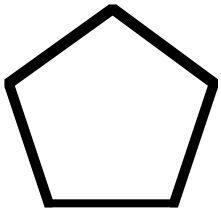
6	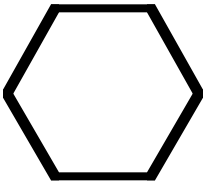
∞	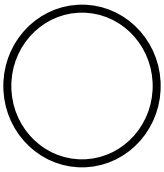