MathFLIX CHALLENGE

Number Sequence: Visual

How many shaded squares are in each picture? Can you predict how many squares will be in the 7th figure?

Term #	1					
Term pattern	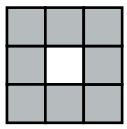	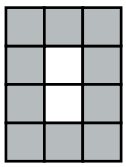	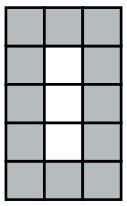	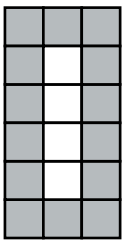	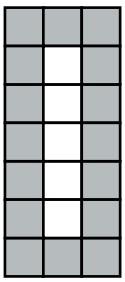	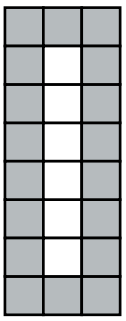
# of shaded squares	8					

How many shaded squares are in each picture? Can you predict how many squares will be in the 5th figure?

Term #				
Term pattern	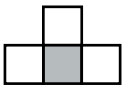	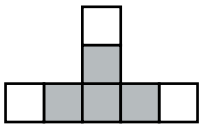	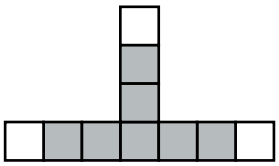	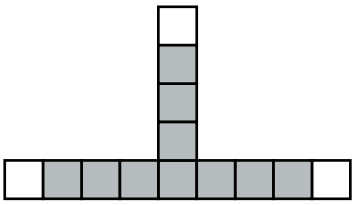
# of shaded squares	1			

How many shaded squares are in each picture? Can you predict how many squares will be in the 7th figure?

Term #				
Term pattern	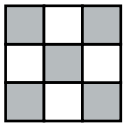	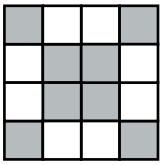	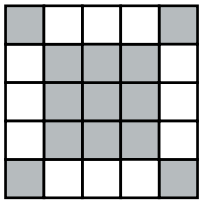	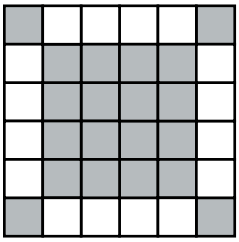
# of shaded squares				